<u>Pythagoras' Theorem Practice</u> (grade C)

80	**53**	**40**	**24**	**60**
25	**72**	**84**	**5**	**36**
75	**12**	**27**	**10**	**13**
15	**16**	**55**	**20**	**65**
30	**45**	**26**	**18**	**85**

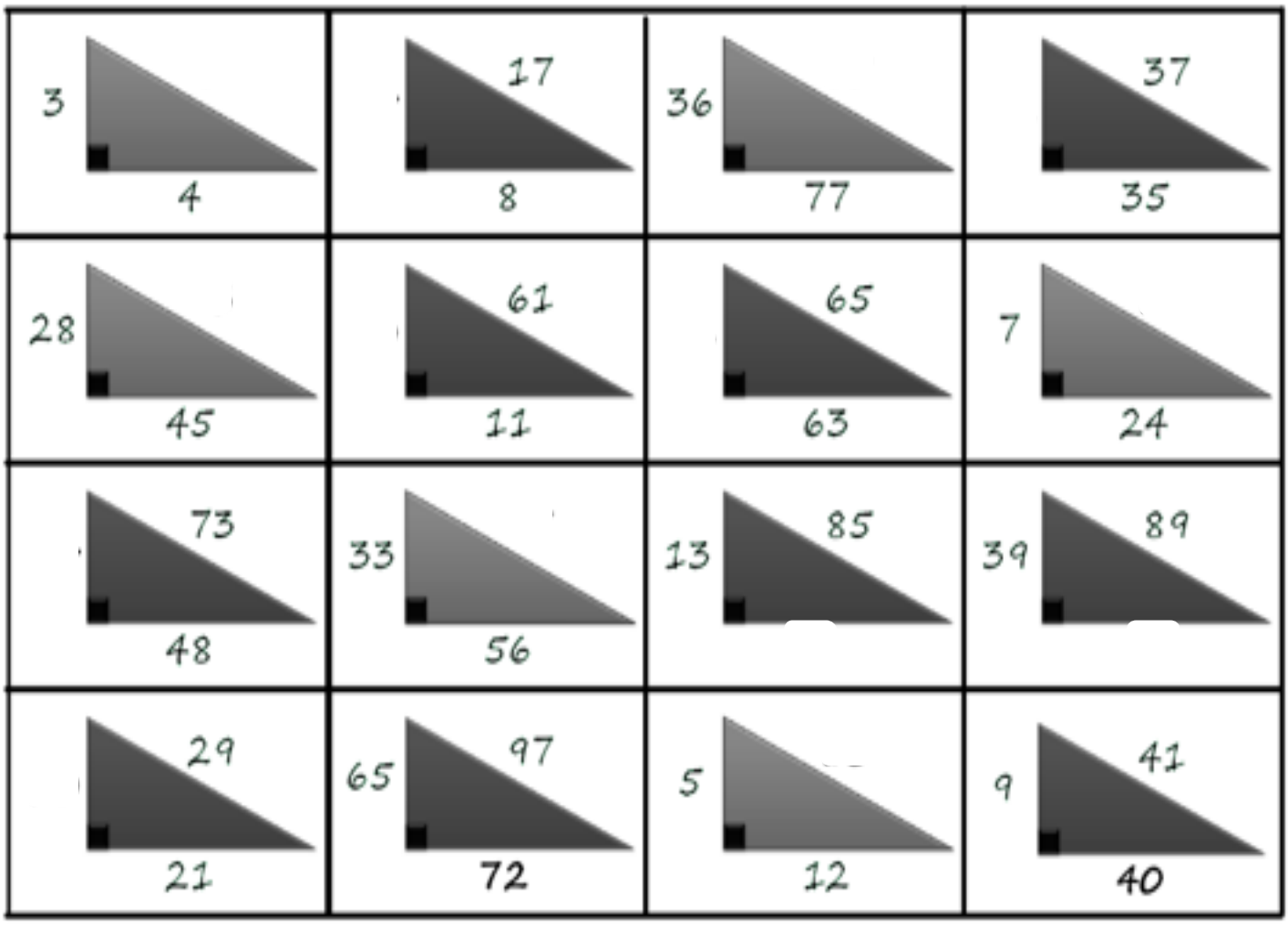

Choose which questions to do.
Calculate missing information and find your answer in the grid above.
Get five in a line and finish!

Confidence level now? ☹ ☺

Pythagoras' Theorem Practice (grade C) ANSWERS

80	53	40		60
25	72	84	5	
	12			13
15	16	55	20	65
				85

Choose which questions to do.
Calculate missing information and find your answer in the grid above.
Get five in a line and finish!

3, 5, 4	15, 17, 8	36, 85, 77	12, 37, 35
28, 53, 45	60, 61, 11	16, 65, 63	7, 25, 24
55, 73, 48	33, 65, 56	13, 85, 84	39, 89, 80
20, 29, 21	65, 97, 72	5, 13, 12	9, 41, 40

Confidence level now? ☹ ☺